Unit 4
Lesson 1

At the zoo

13

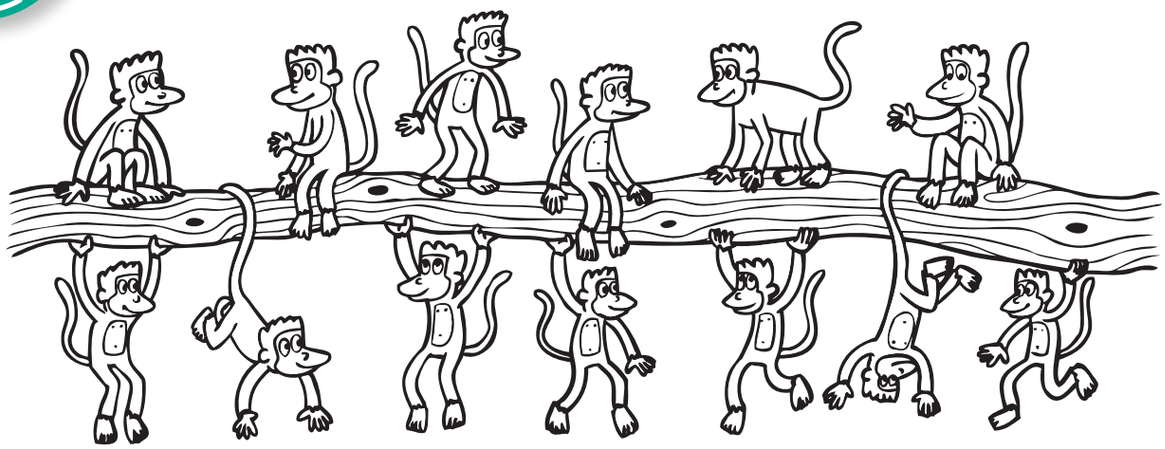

10 + 3 = 13

1

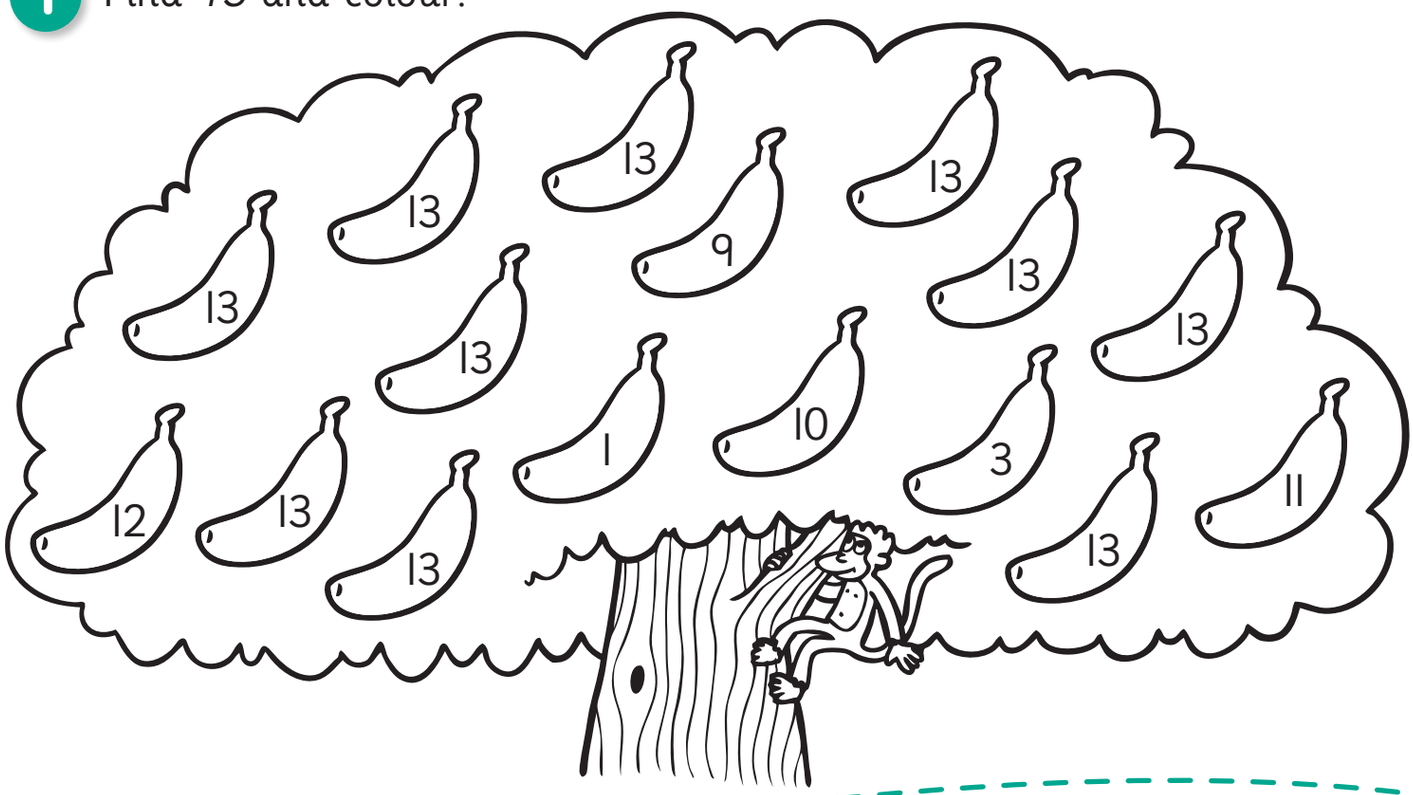

Find *13* and colour.

1 Find the bananas with the number 13 and colour.

9780230455764_U4_pp28_35.indd 28 06/02/2014 11:31

2 Count and write.

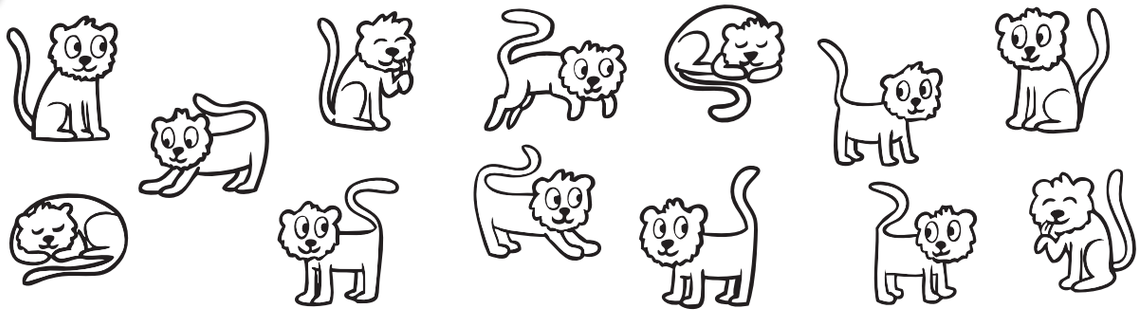

Enough? Count and circle.

a 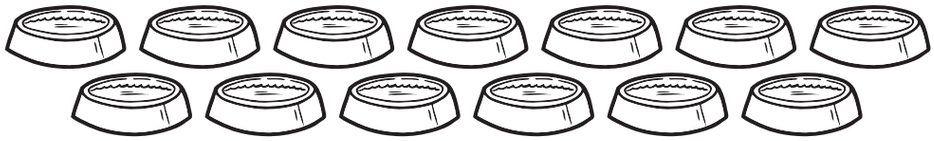

yes / no

b 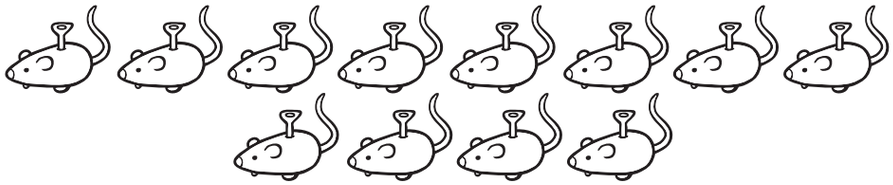

yes / no

c 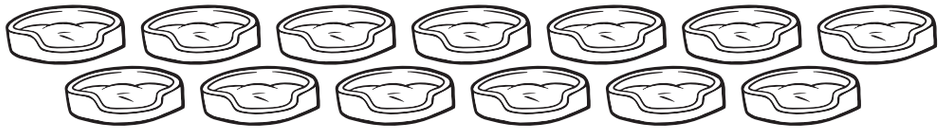

yes / no

d 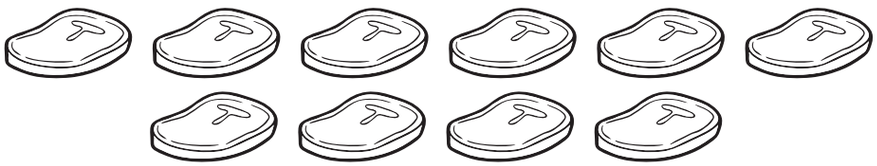

yes / no

3 Write.

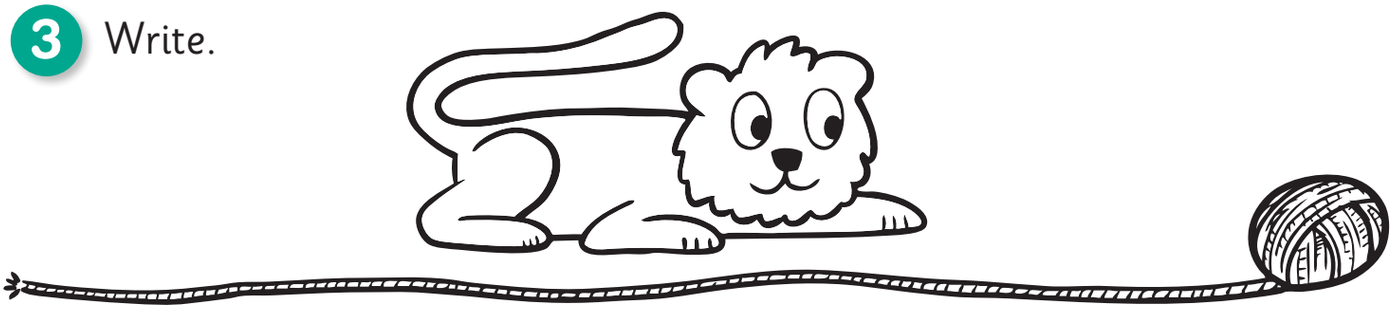

_ _ 3 _ _ _ _ 8 _ _ _ 12 _

2 Count the lions and write. Then count the items and circle: *yes* if there are enough and *no* if there aren't.

3 Write the missing numbers.

9780230455764_U4_pp28_35.indd 29 06/02/2014 11:31

14

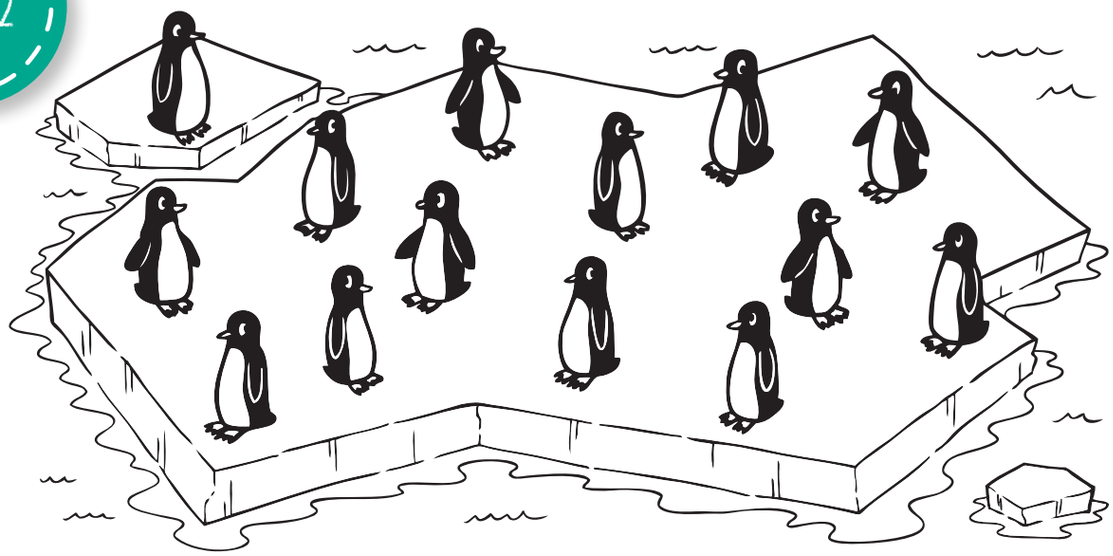

$$10 + 4 = 14$$

1

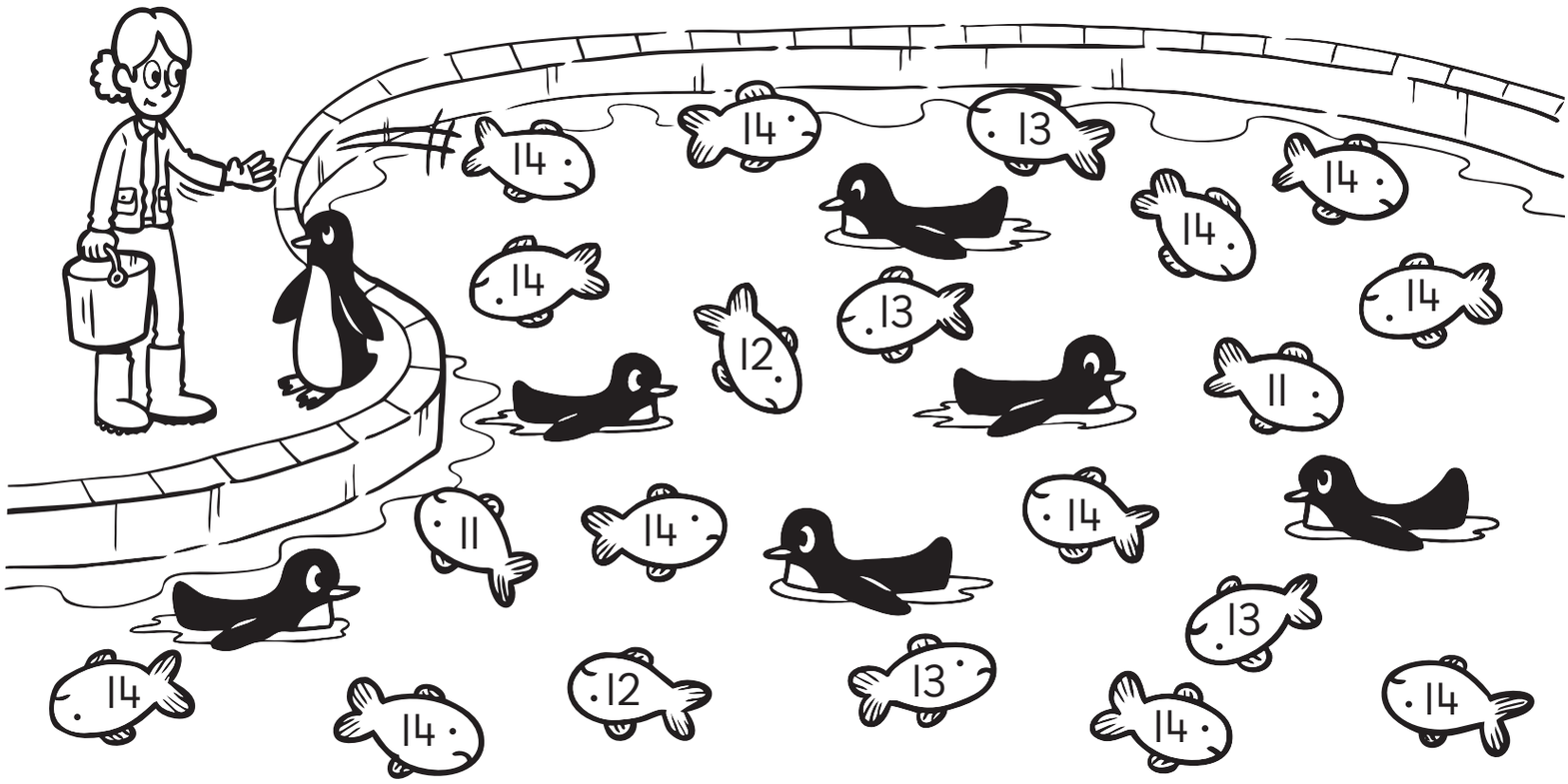

Find *14* and circle.

1

Find and circle the fish with the number 14.

9780230455764_U4_pp28_35.indd 30 06/02/2014 11:31

2 Count and circle. Then write.

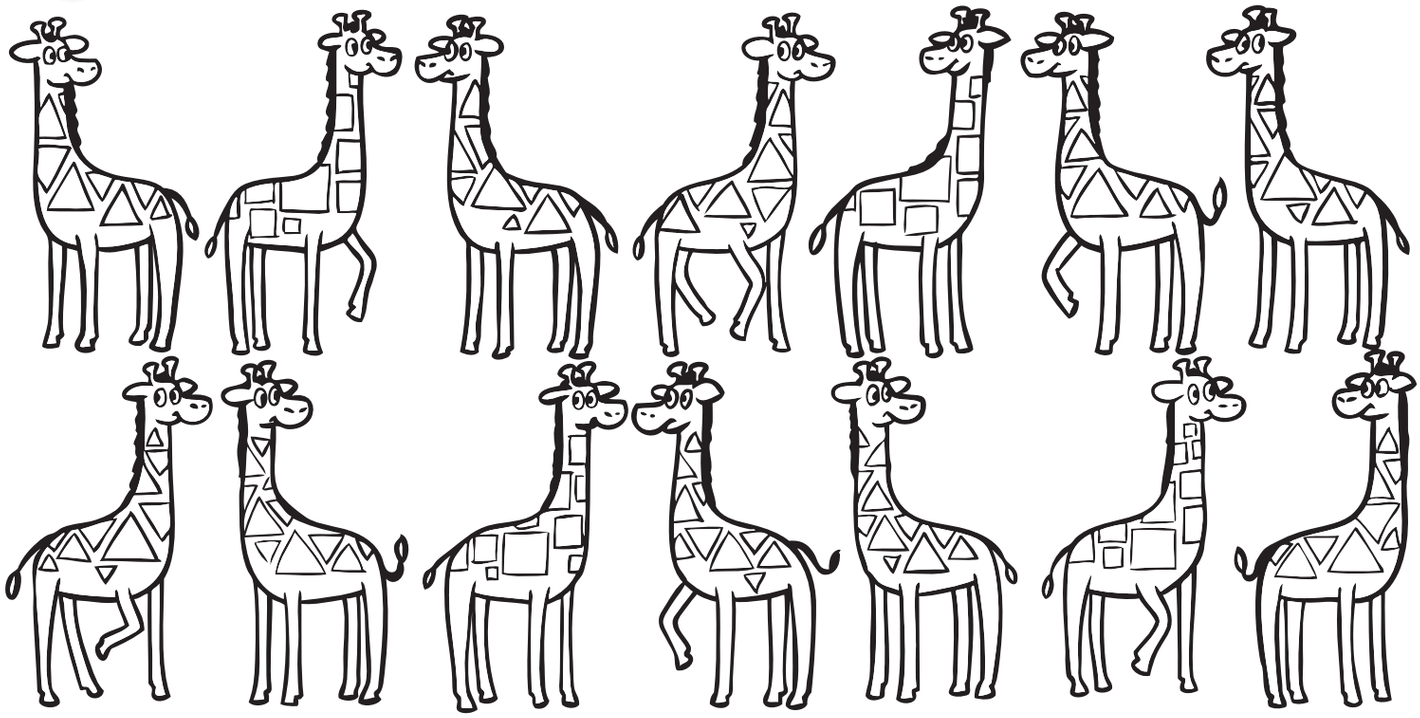

a How many giraffes have triangles △ ? ☐

b How many giraffes have squares □ ? ☐

c How many giraffes altogether? ☐

3 Write.

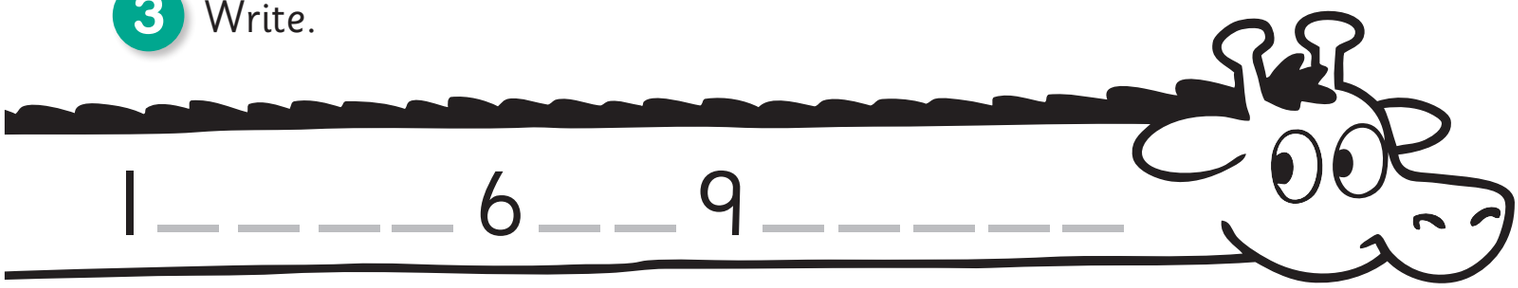

2 Count the giraffes with triangles, then the giraffes with squares. Then count the total number of giraffes and write.

3 Write the missing numbers.

9780230455764_U4_pp28_35.indd 31 06/02/2014 11:31

4 Lesson 3

15

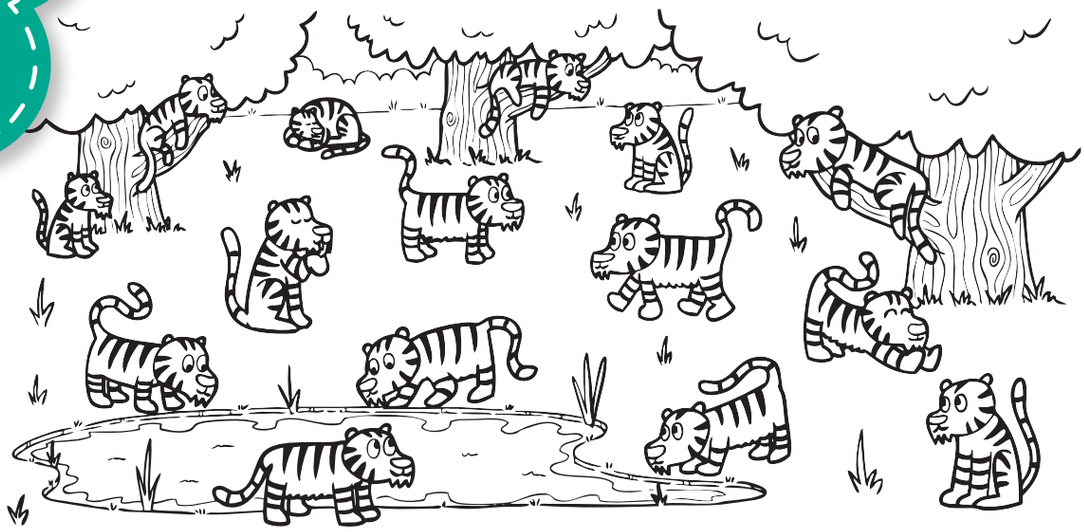

10 + 5 = 15

1

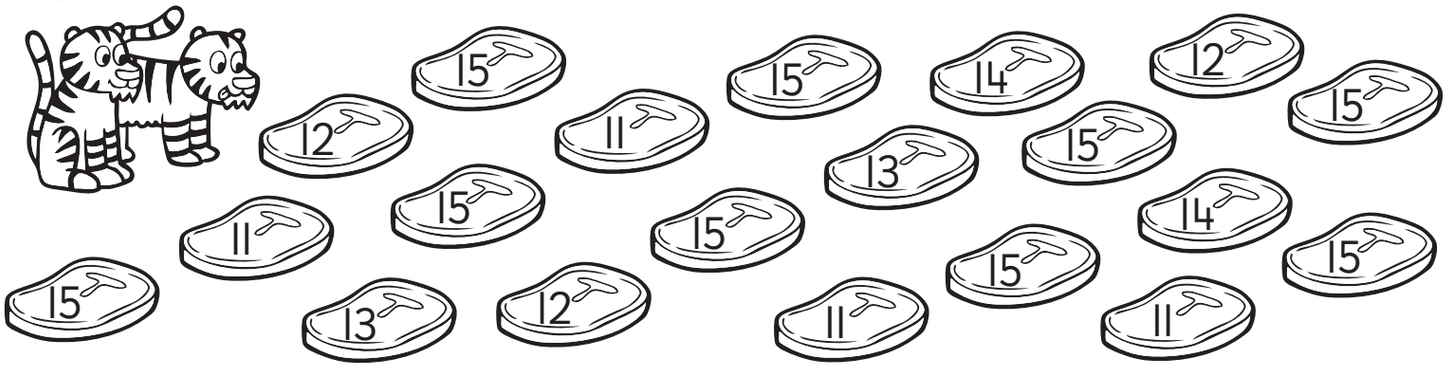

Find *15* and colour.

2

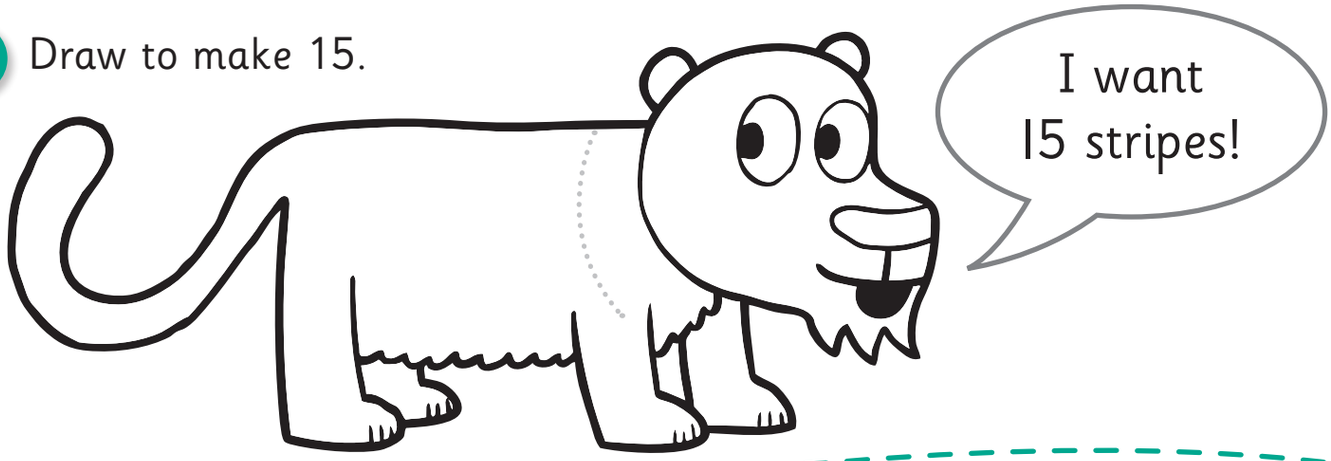

Draw to make 15.

1 Find and colour the steaks with the number 15.

2 Draw to make 15 stripes altogether.

9780230455764_U4_pp28_35.indd 32 06/02/2014 11:31

3 Count and write.

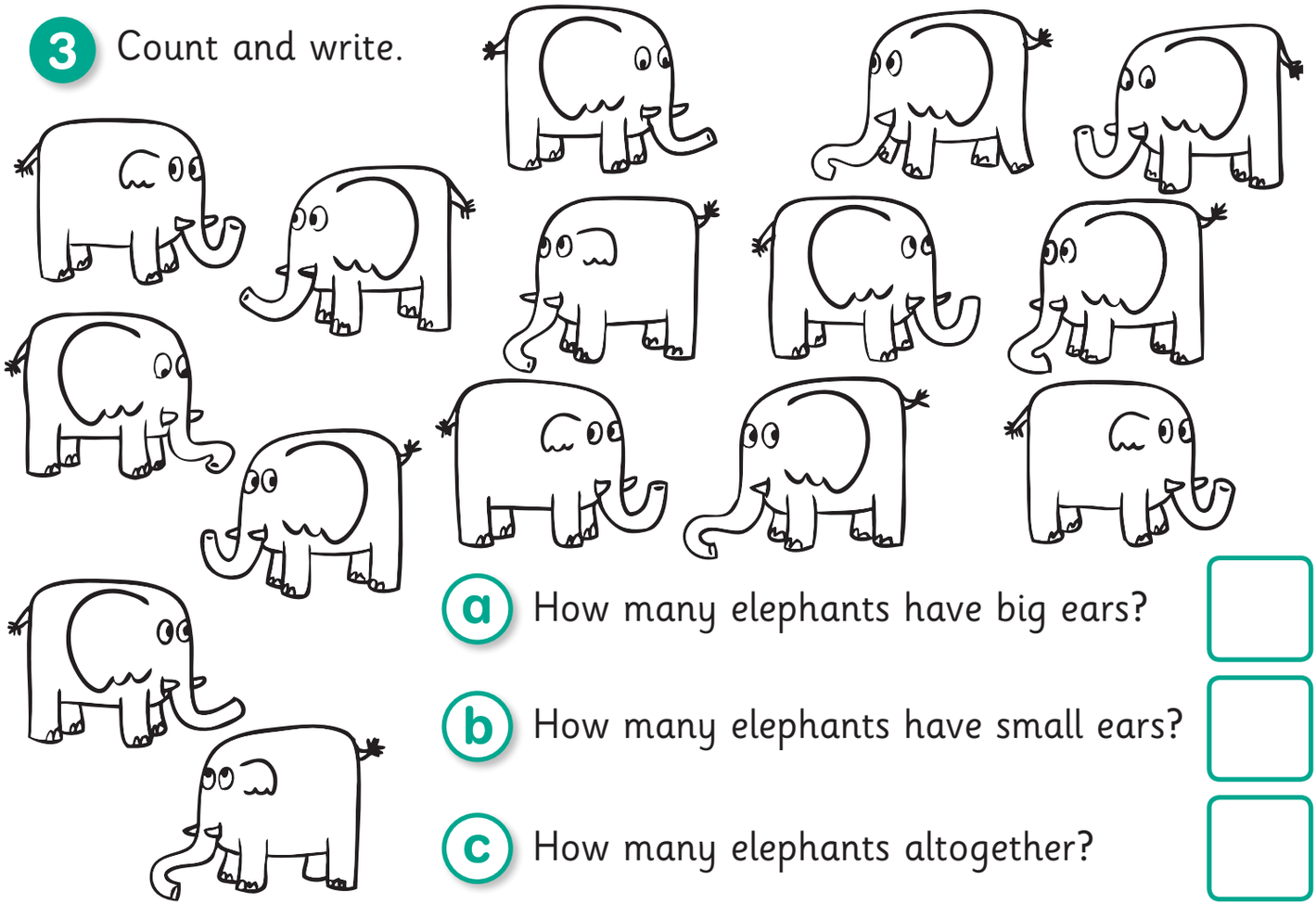

a How many elephants have big ears?

b How many elephants have small ears?

c How many elephants altogether?

4 Draw.

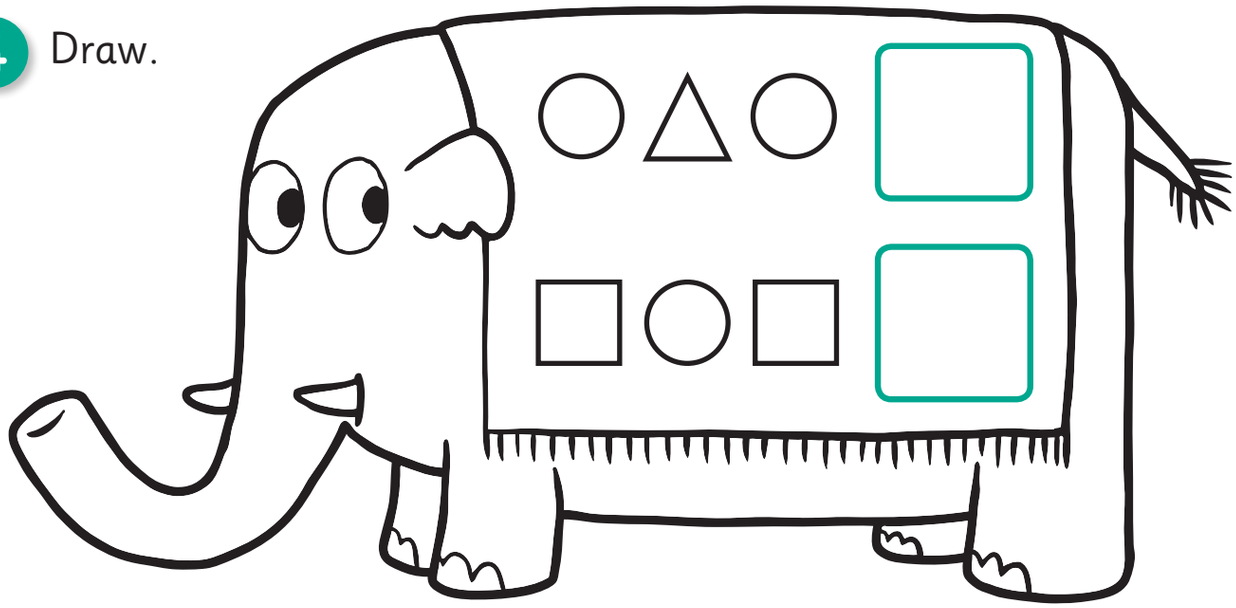

3

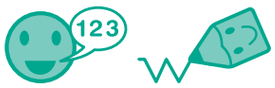

Count the elephants with big ears and small ears and write the numbers. Then count the total number of elephants and write.

4

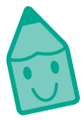

Work out the pattern and draw the next shape.

9780230455764_U4_pp28_35.indd 33 06/02/2014 11:31

4 Lesson 4

1

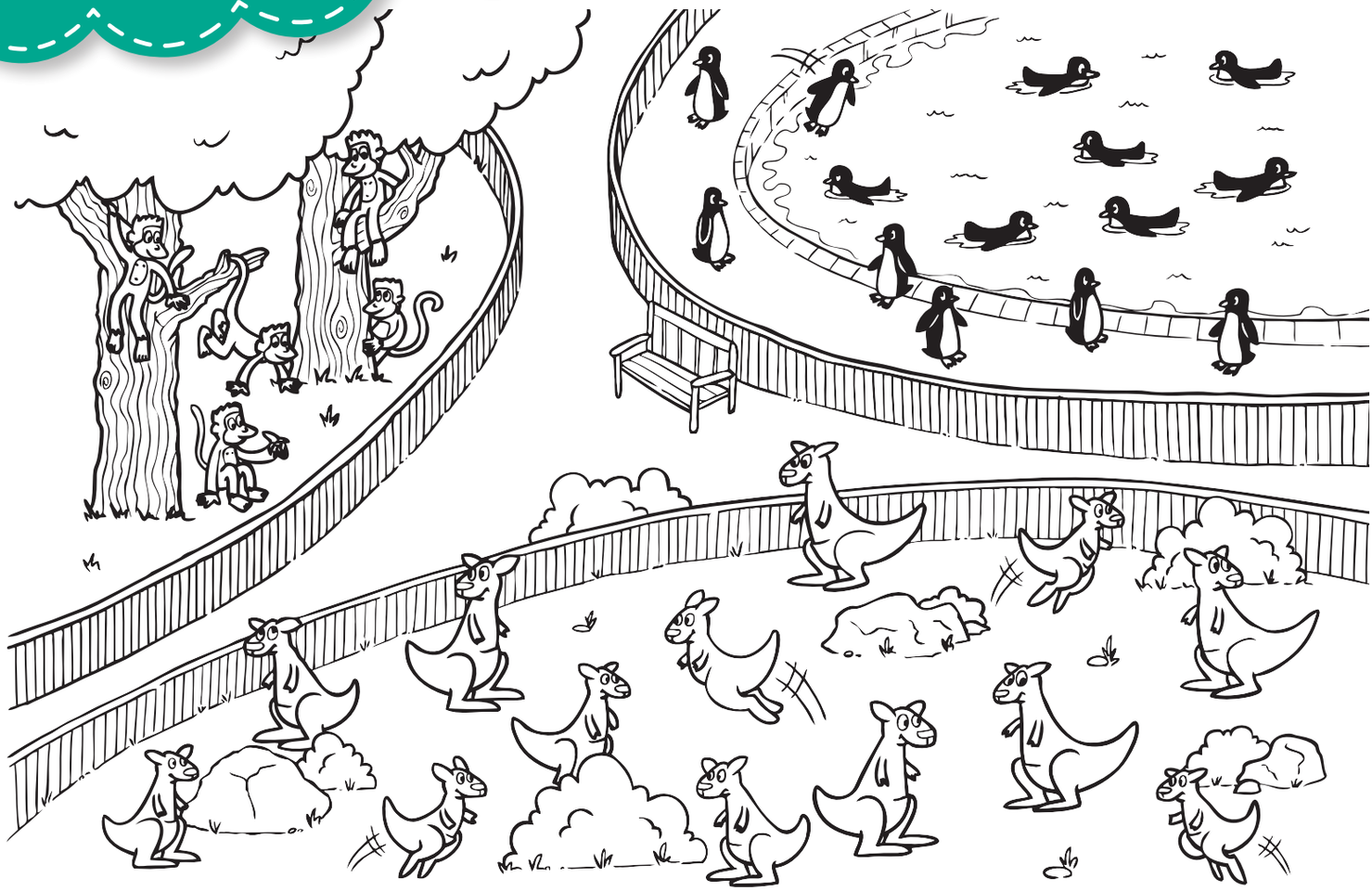

Guess and circle. Then count and write.

a 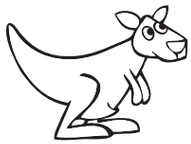 I guess 6 / 13 / 8 I count ☐

b 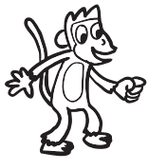 I guess 15 / 10 / 5 I count ☐

c 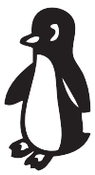 I guess 9 / 2 / 14 I count ☐

1

Guess how many of each animal there are and circle.
Then count and write to check your guess.

9780230455764_U4_pp28_35.indd 34 06/02/2014 11:31

2 Count and circle.

a 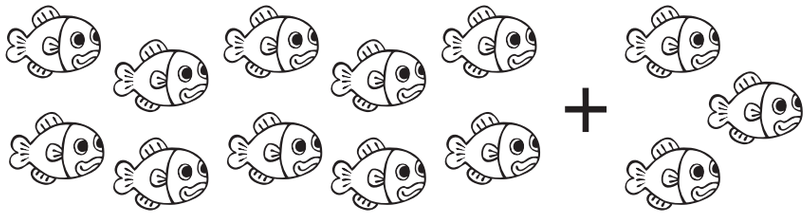 = 10 / 13 / 12

b 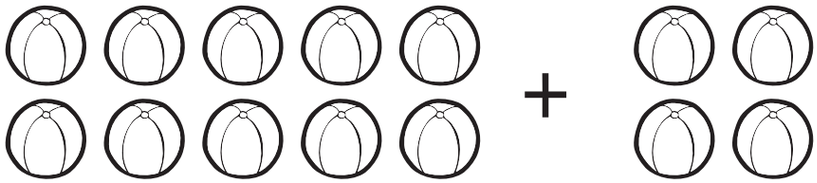 = 14 / 11 / 12

c 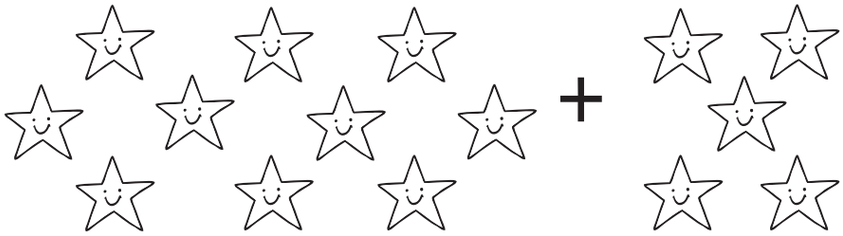 = 5 / 15 / 13

3 Count and colour.

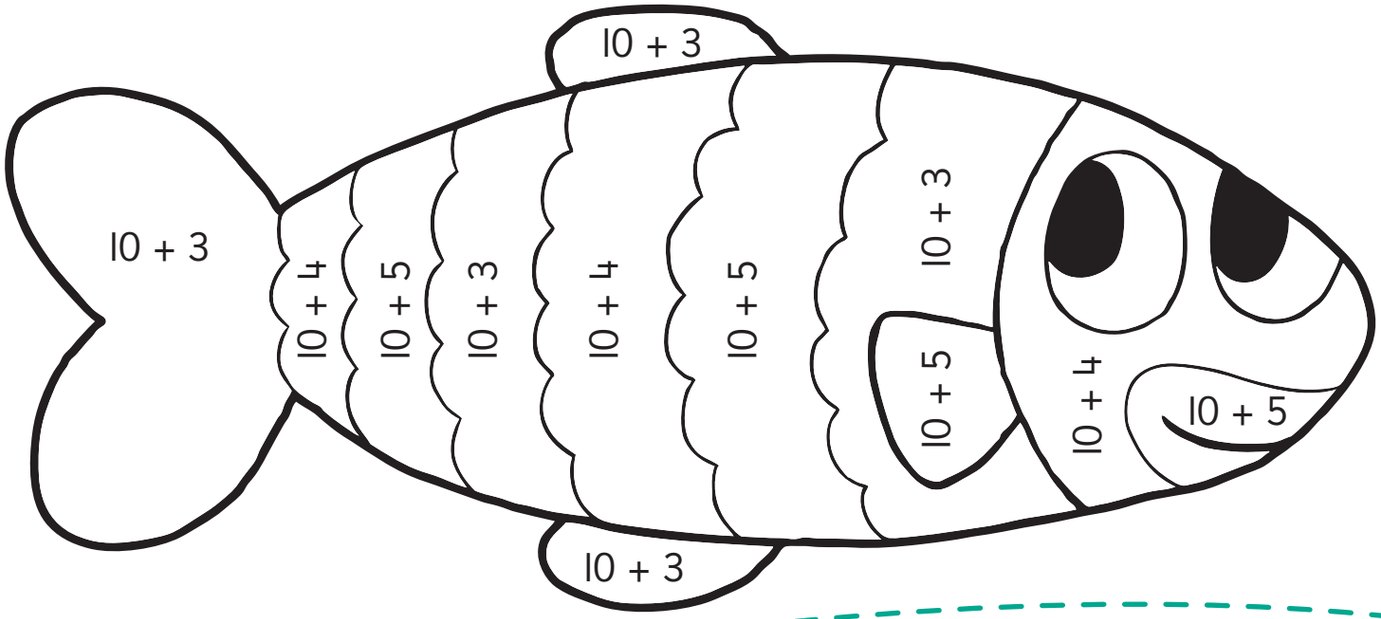

13 = red 14 = yellow 15 = blue

2 Count and circle the correct total.

3 Do the sums in the picture and colour using the code.

9780230455764_U4_pp28_35.indd 35 06/02/2014 11:31